## Volume as the integral of cross-sectional area

If a solid body $B$ is extended along some axis, say $a \leq x \leq b$, and for each $x$ the area of the cross-section perpendicular to the axis is $A(x)$, then we can approximate the volume of $B$ with a Riemann sum

$$V \approx \sum_{i=1}^{n} A(x_i^*)\Delta x_i$$

where we partition the interval $[a, b]$ ito $n$ pieces and choose sample points $x_i^*$ in each interval

$$x_0 = a < x_1 < x_2 < \ldots < x_n = b,\ x_{i-1} \leq x_i^* \leq x_i,\ \Delta x_i = x_i - x_{i-1}.$$

Assuming $A$ is continuous as a function of $x$, the limit of these approximations (as $n \to \infty$ and $\max\{\Delta x_i : 1 \leq i \leq n\} \to 0$) becomes an integral, which we take to be the volume of the body $B$

$$V := \int_a^b A(x)dx.$$

To summarize, we obtain the volume of $B$ by integrating its cross-sectional areas $A(x)$ with respect to $x$ along some axis.

Examples:

- We can find the volume of a sphere $4\pi R^3/3$ by centering it at the origin and cutting perpendicular to the $x$-axis to get cross-sections that are disks of area $A(x) = \pi r^2$, with $r = \sqrt{R^2 - x^2}$. We get

$$V = \int_{-R}^{R} \pi(R^2 - x^2)dx = 2\pi \int_0^R (R^2 - x^2)dx = 2\pi(R^2 x - x^3/3)\Big|_0^R = 4\pi R^3/3.$$

- We can find the volume of a right cone of height $h$ (with any base area $A$) by cutting perpendicular to its height. The cross-sectional area will be $A(x) = \left(\frac{x}{h}\right)^2 A$ (if we put the "point" of the cone at $x = 0$). Hence the volume is

$$\int_0^h \left(\frac{x}{h}\right)^2 A dx = A\frac{x^3}{3h^2}\Big|_0^h = \frac{1}{3}Ah,$$

  i.e. the volume is "one-third base times height" as expexted.

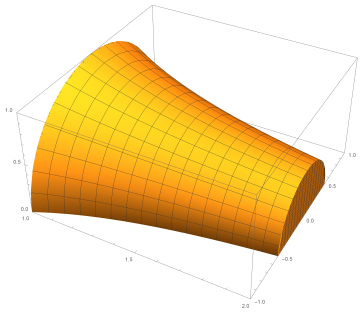

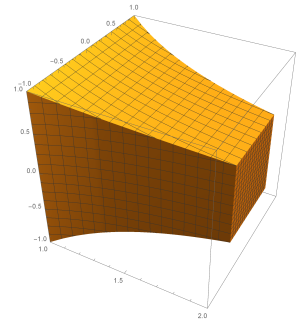

- What are the volumes of the solids pictured below? [The cross-sections are half-disks and squares, the radii and half the side-lengths are given by $f(x) = 1/x$ with $1 \leq x \leq 2$]. What if we let $1 \leq x < \infty$?

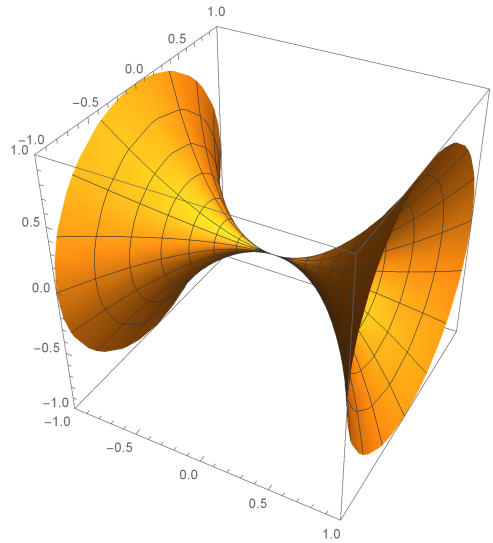

- What is the volume of the solid obtained by rotating the graph of $y = x^2$, $-1 \leq x \leq 1$, around the $x$-axis? [The cross-sections will be disks of radius $y$.]

- What is the volume of a regular tetrahedron with side length $a$? (Answer: $\frac{a^3}{6\sqrt{2}}$.)